Add whole numbers with more than 4 digits (column method)

1 Complete the calculations.

a)

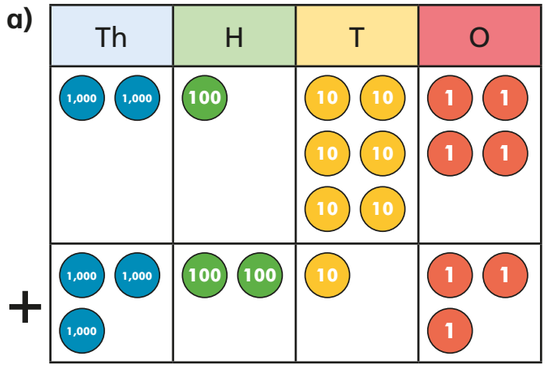

	2	1	6	4	
+	3	2	1	3	

b)

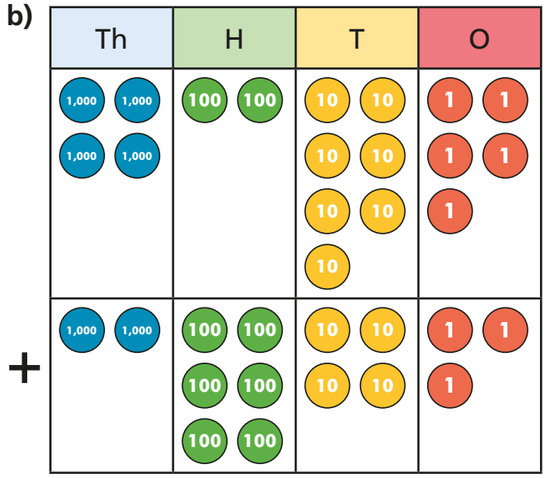

	4	2	7	5	
+	2	6	4	3	

2 Complete the column additions.

	7	4	3	5	
+	2	4	5	6	

	7	4	3	5	
+	2	4	6	6	

	7	4	3	5	
+	2	5	6	6	

	7	4	3	5	
+	3	5	6	6	

What do you notice about each addition?

What stays the same? What changes?

3

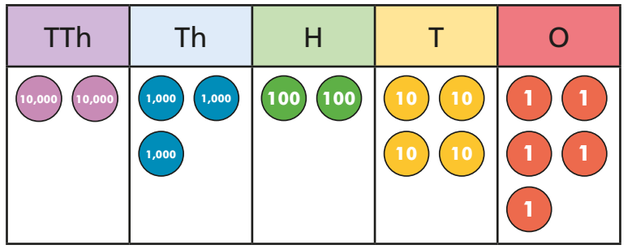

Complete the additions. Use the place value chart to help you.

a) 23,245 + 14,323 = ☐

b) 23,245 + 14,328 = ☐

c) 23,245 + 14,846 = ☐

d) ☐ + 23,245 = 35,490

© White Rose Maths 2019

4 Use the column method to work out the additions.

a) £36,000 + £19,420

b) 40,720 g + 6,872 g

c) 843 cm + 15,611 cm

d) £17,320 + £6,009 + £34,871

5 The table shows the number of home and away fans attending three football matches.

Match	Home fans	Away fans
1	53,640	12,930
2	42,630	18,340
3	35,480	32,490

Which match had the greatest total attendance?

6 Complete the additions.

a)

			4		1	
	+	2		8		4
		8	9	9	2	6

b)

			4		9	
	+	2		8		4
		8	9	9	2	6

7 Complete the additions.

a) 735 + ☐ = 1,000

b) 1,026 + ☐ = 10,000

c) ☐ + 872 = 10,000

8 Mr Hall has written these additions on the board.

324,846 + 12,475

17,654 + 2,935

Dexter's workings

	3	2	4	8	4	6
+		1	2	4	7	5
	3	3	6	2	1	1
				1	1	1

Eva's workings

	1	7	6	5	4
+	2	9	3	5	
	4	7	0	0	4
	1	1	1		

Explain the mistakes that Dexter and Eva have made.

© White Rose Maths 2019