Estimate volume

1

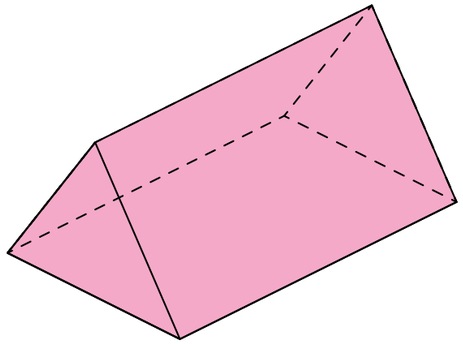

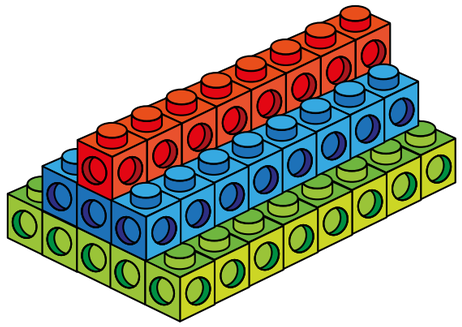

Rosie is using cubes to estimate the volume of a triangular prism.

a) Why do you think Rosie stacked her cubes like this?

b) The volume of each cube is 1 cm^3

Work out an estimate for the volume of the triangular prism.

Show your workings.

40 + 24 + 8 = 72

volume ≈ 72 cm^3

c) Why is the answer only an estimate?

It isn't exactly the same shape and size as the triangular prism.

d) Do you think the estimate is more or less than the actual volume?

2

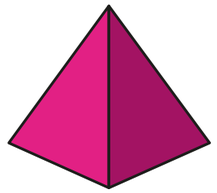

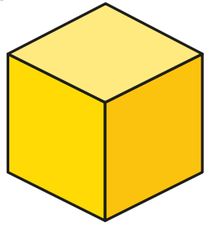

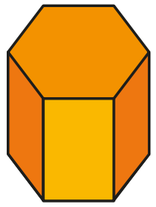

Here are some 3D shapes.

Rosie uses cubes to estimate the volume of each shape.

Each cube has a volume of 1 cm^3

a) Tick the representation that will give Rosie the best estimate for the volume of the cube.

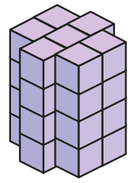

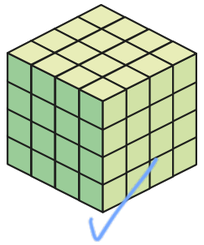

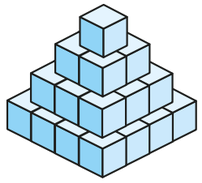

Estimate the volume of the cube. 64 cm^3

b) Tick the representation that will give Rosie the best estimate for the volume of the hexagonal prism.

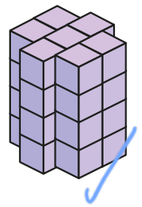

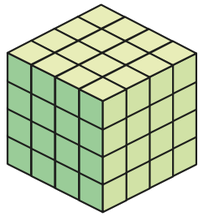

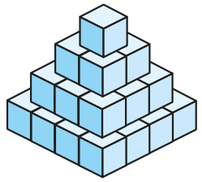

Estimate the volume of the hexagonal prism. 28 cm^3

c) Tick the representation that will give Rosie the best estimate for the volume of the square based pyramid.

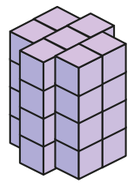

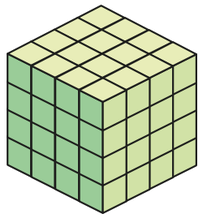

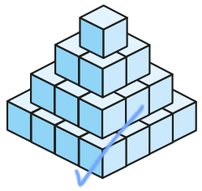

Estimate the volume of the square based pyramid. 30 cm^3

© White Rose Maths 2020

3

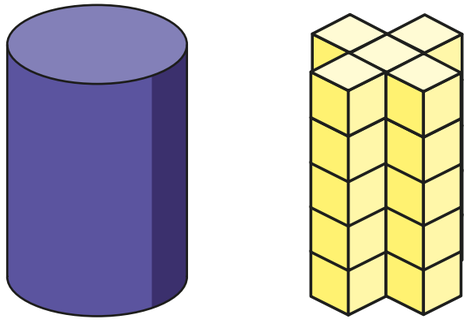

Jack has used cubes to estimate the volume of a cylinder.

Each cube has a volume of 1 cm^3

a) Estimate the volume of the cylinder.

volume ≈ 25 cm^3

b) Will the actual volume be greater than or less than your estimate?

greater

Explain your answer.

The cubes wouldn't fill the entire space inside the cylinder.

4 Use cubes to estimate the volume of objects in your classroom.

Record some of your answers here. Various answers.

_____ ≈ ☐ cubes _____ ≈ ☐ cubes

_____ ≈ ☐ cubes _____ ≈ ☐ cubes

Compare answers with a partner.

5

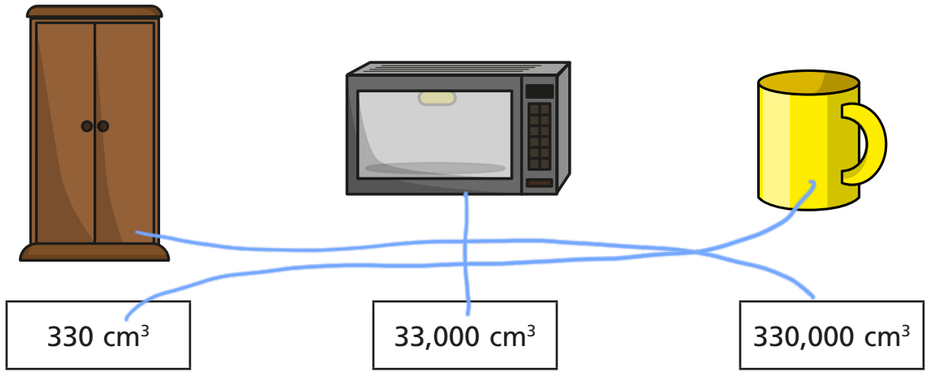

Match the object to its approximate volume.

How did you decide?

6 A shopkeeper is estimating the volume of a fridge.

The fridge holds 40 bottles of water.

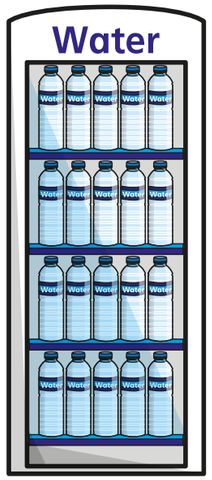

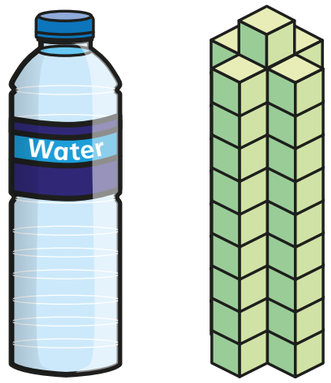

The shopkeeper uses cubes to estimate the volume of one bottle of water.

Each cube has a volume of 10 cm^3

46 cubes

Estimate the volume of the fridge.

460 cm^3 × 40 = 18,400 cm^3

volume ≈ 18,400 cm^3

Does this mean that all fridges have the same volume?

© White Rose Maths 2020