# Efficient subtraction

**1** **a)** Use the column method to work out 704 – 696

| | | | | | |
|---|---|---|---|---|---|
| | | H | T | O | |
| | | 7 | 0 | 4 | |
| | – | 6 | 9 | 6 | |
| | | | | | |
| | | | | | |

**b)**

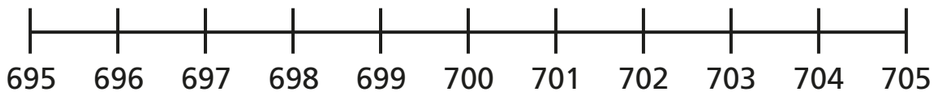

Count on the number line to work out 704 – 696

**c)** Which method do you prefer? _____

Why?

_____

_____

**2** Complete the subtractions by counting on.

**a)** 902 – 897 = ☐

**b)** 1,902 – 1,894 = ☐

**c)** 2,027 – 1,999 = ☐

**3** **a)** Use column subtraction to complete the calculations.

| | | | | | |
|---|---|---|---|---|---|
| | | H | T | O | |
| | | 7 | 0 | 0 | |
| | – | 3 | 4 | 8 | |
| | | | | | |
| | | | | | |

| | | | | | | |
|---|---|---|---|---|---|---|
| | | Th | H | T | O | |
| | | 6 | 0 | 0 | 0 | |
| | – | 2 | 1 | 4 | 5 | |
| | | | | | | |
| | | | | | | |

What do you notice?

_____

_____

Rosie and Amir have calculated 700 – 348 using different methods.

**b) Rosie's method**

| | | | | | |
|---|---|---|---|---|---|
| | | H | T | O | |
| | | 6 | 9 | 9 | |
| | – | 3 | 4 | 8 | |
| | | 3 | 5 | 1 | |
| | | | | | |

351 + 1 = 352

so 700 – 348 = 352

Use Rosie's method to work out 6,000 – 2,145

| | | | | | | | | | | | | | | | | |
|---|---|---|---|---|---|---|---|---|---|---|---|---|---|---|---|---|
| | | | | | | | | | | | | | | | | |
| | | | | | | | | | | | | | | | | |
| | | | | | | | | | | | | | | | | |
| | | | | | | | | | | | | | | | | |
| | | | | | | | | | | | | | | | | |

**c) Amir's method**

| | | H | T | O |
|---|---|---|---|---|
| | | 7 | 0 | 0 |
| | – | 3 | 4 | 8 |
| | | 3 | 5 | 2 |

| | | H | T | O |
|---|---|---|---|---|
| | | 6 | 9 | 9 |
| | – | 3 | 4 | 7 |
| | | 3 | 5 | 2 |

Use Amir's method to work out 6,000 – 2,145

**d)** Whose method do you prefer, Rosie's or Amir's?

**4** Use the column method to work out the subtractions.

**a)** 500 – 341

**b)** 1,000 – 729

**c)** £3,000 – £2,782

**d)** 10,000 mm – 7,302 mm

**5** A theme park has 3,002 light bulbs.

1,785 of the light bulbs are blue.

How many bulbs are not blue?

Use a method where you subtract 3 from each number.

**6**

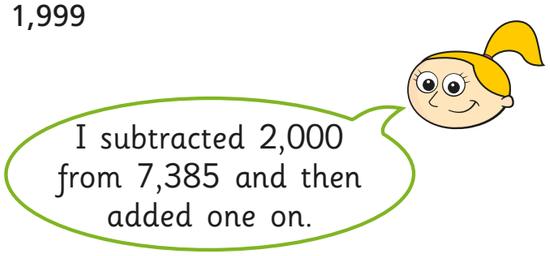

Eva is working out 7,385 – 1,999

7,385 – 2,000 = 5,385

7,385 – 1,999 = 5,386

**a)** Explain why Eva's method works.

**b)** Explain a different method that Eva could have used.

The method should involve changing each number before subtracting.

**c)** Work out the subtractions mentally.

4,512 – 2,999 =

5,147 – 997 =

3,704 – 2,998 =

© White Rose Maths 2019