Year 4

Area

Name _____

1

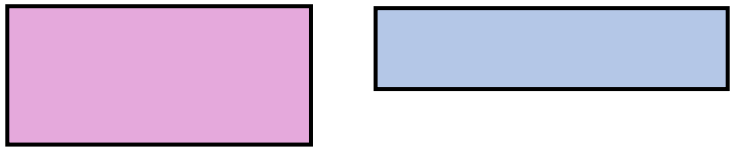

Tick the shape with the greatest area.

1 mark

2

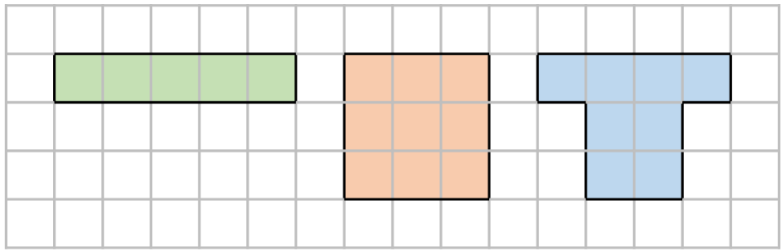

Match each shape to its area.

5 squares 8 squares 9 squares

2 marks

3

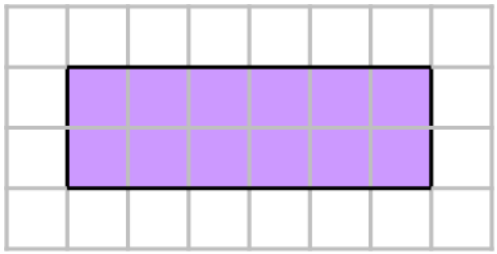

What is the area of the rectangle?

_____ squares

1 mark

4

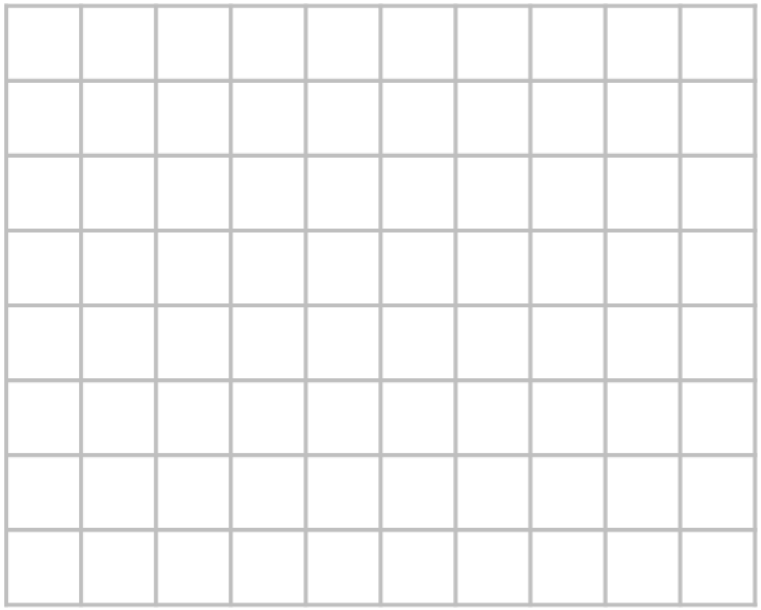

Draw two different shapes with an area of 8 squares.

2 marks

5

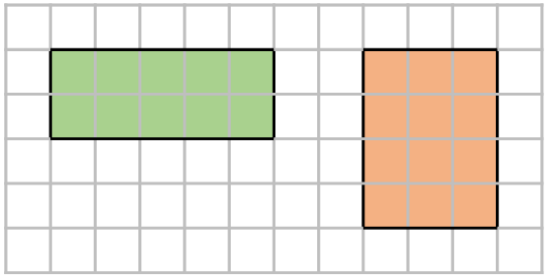

Which shape has the greatest area?

Explain your answer.

2 marks

6 What is the area of each shape?

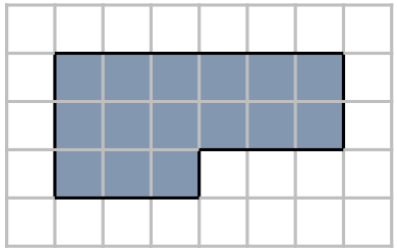

_____ squares

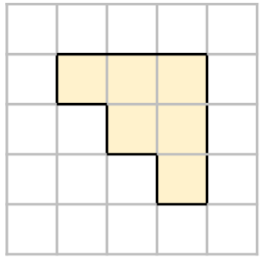

_____ squares

2 marks

7

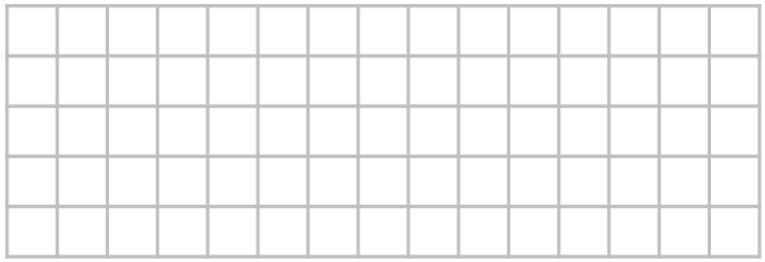

Draw a rectangle with an area of 15 squares.

1 mark

8

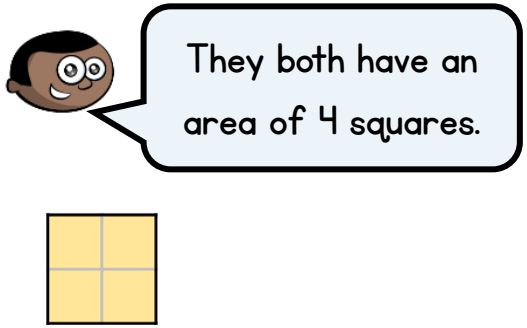

Mo says that these two shapes have the same area.

Is Mo correct? Explain your answer.

2 marks

9

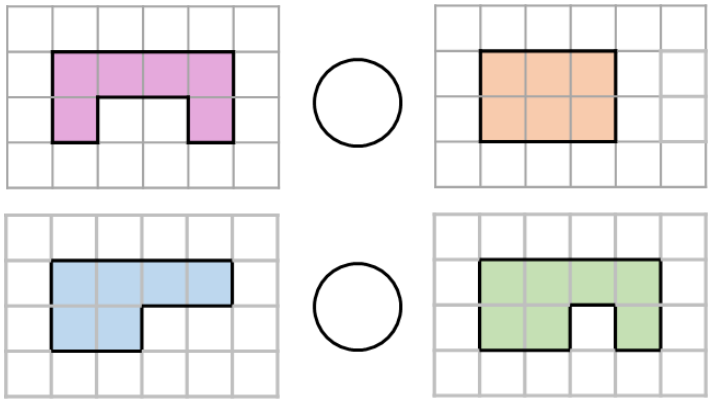

Use <, > or = to compare the areas.

2 marks

Circle how confident you feel with area.

1	2	3	4	5
Not confident				Very confident