1

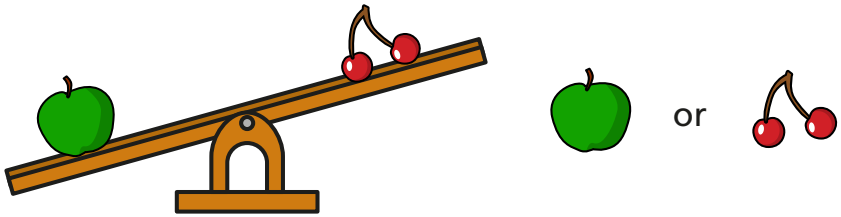

Which object is heavier?

How do you know?

2

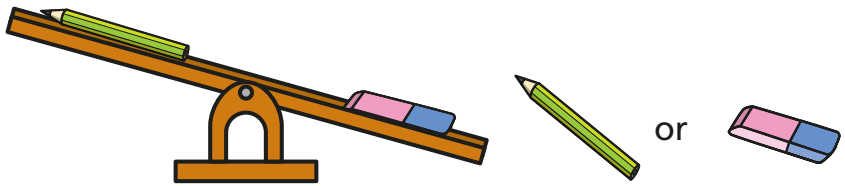

Which object is lighter?

How do you know?

3

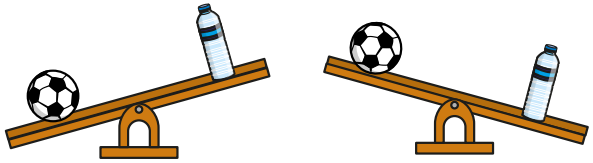

The ball is lighter than the bottle.

Which picture shows this?

4 Choose a phrase to complete the sentences.

more than | less than | the same as

a)

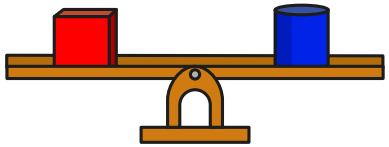

The cube weighs _____ the cylinder.

b)

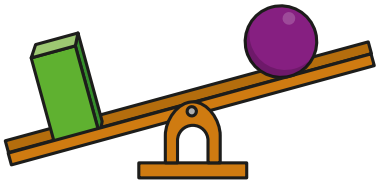

The cuboid weighs _____ the sphere.

© White Rose Maths 2019