1 Look at the picture.

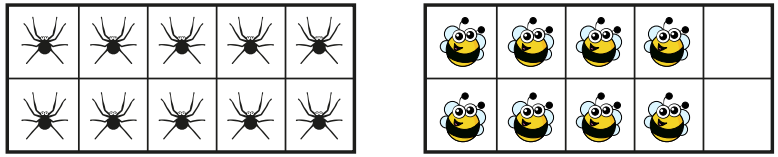

Complete the part-whole model and fact family.

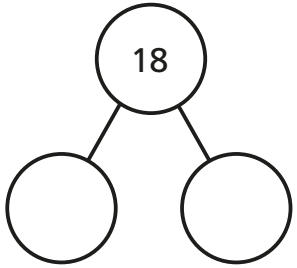

☐ + ☐ = 18

☐ + ☐ = 18

18 – ☐ = ☐

18 – ☐ = ☐

Can you write each number sentence a different way?

2 Complete the fact family for each bar model.

a)

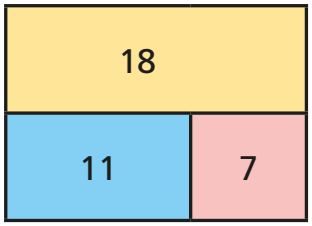

☐ + ☐ = ☐

☐ + ☐ = ☐

☐ – ☐ = ☐

☐ – ☐ = ☐

b)

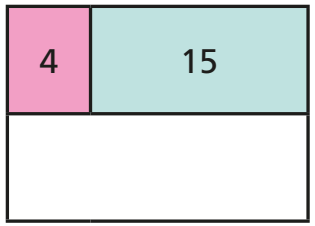

☐ = ☐ + ☐

☐ = ☐ + ☐

☐ = ☐ – ☐

☐ = ☐ – ☐

c) Draw your own bar models.

Ask a partner to write the fact family to match.

© White Rose Maths 2019