Lines of Symmetry

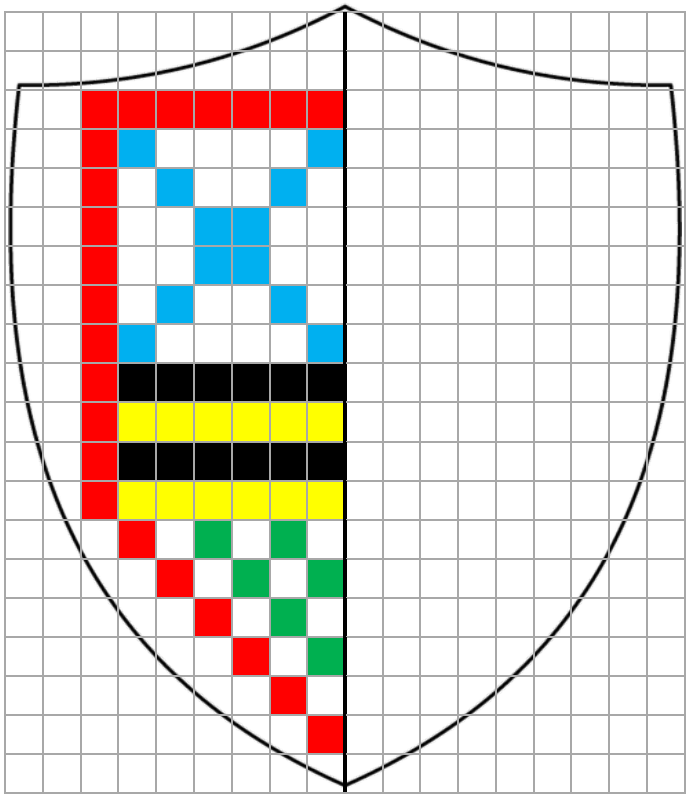

This is the shield of Sir Learnalot. It has a vertical line of symmetry in the middle.

Complete the pattern so that the shield is symmetrical.
Remember to…

- Count the squares from the mirror line.
- Count the same number of squares on the other side.

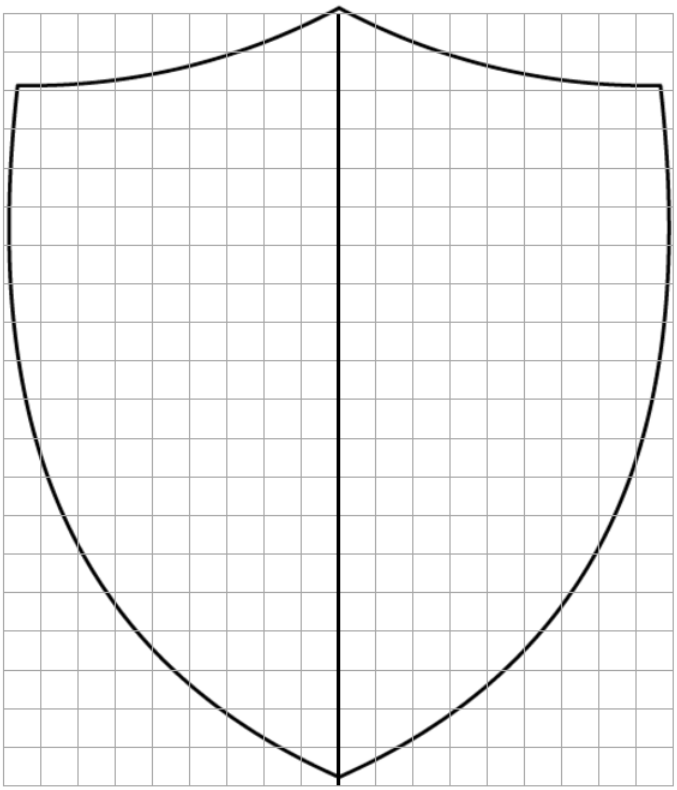

Then try creating your own symmetrical shield. We've given you a blank shield.

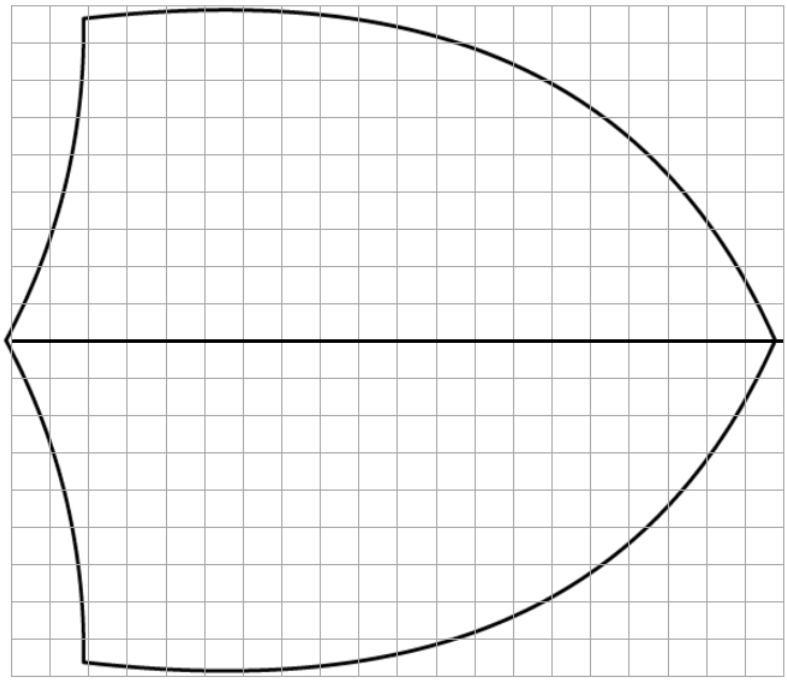

Then try the horizontal line of symmetry (tip… how would turning the paper help?)

Castle Labyrinth

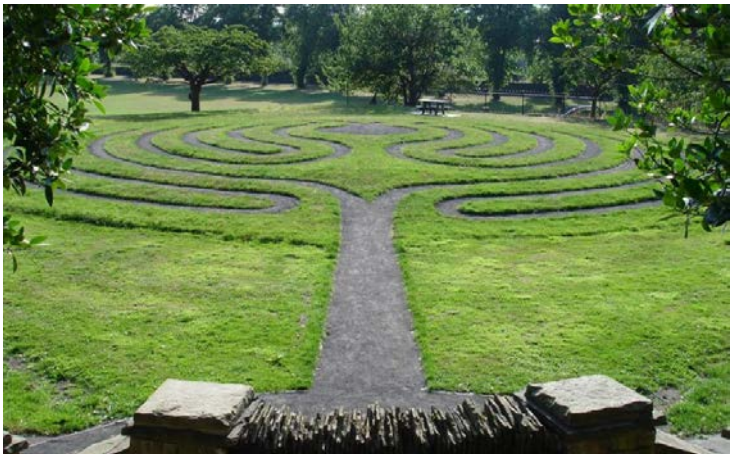

https://www.visitlancashire.com/things-to-do/clitheroe-castle-labyrinth-p51310

Clitheroe Castle has a labyrinth.

Create your own symmetrical labyrinth.

- Will the line of symmetry be vertical or horizontal?
- What will be in the centre… the castle, treasure?

Use this grid to help design the labyrinth.