Sort 3-D shapes

1 Circle the odd one out and complete the sentence.

a)

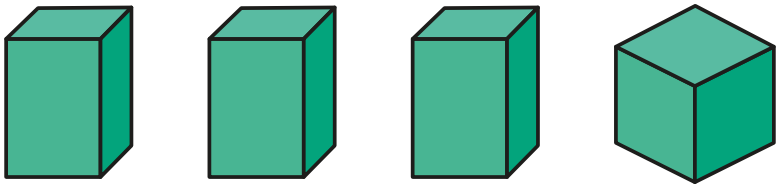

The odd one out is a _____.

b)

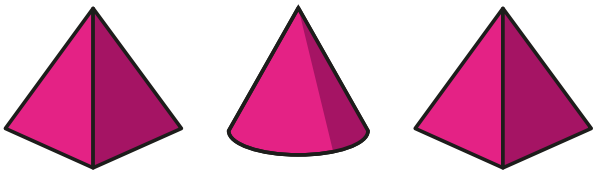

The odd one out is a _____.

2

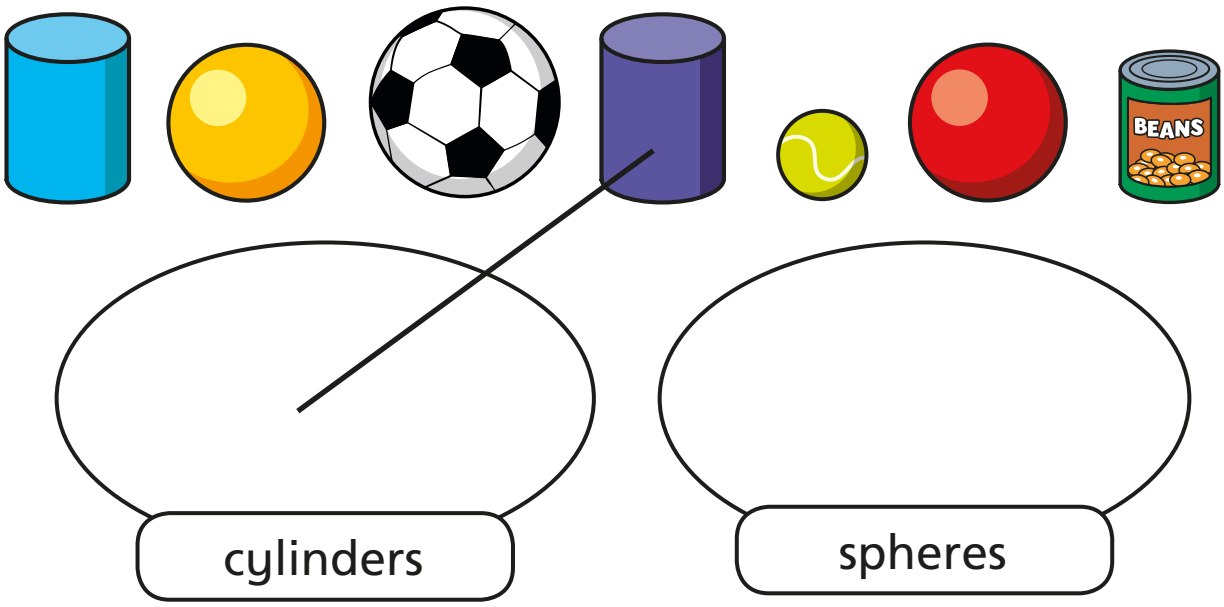

Draw lines to sort the shapes into groups.

The first one has been done for you.

3

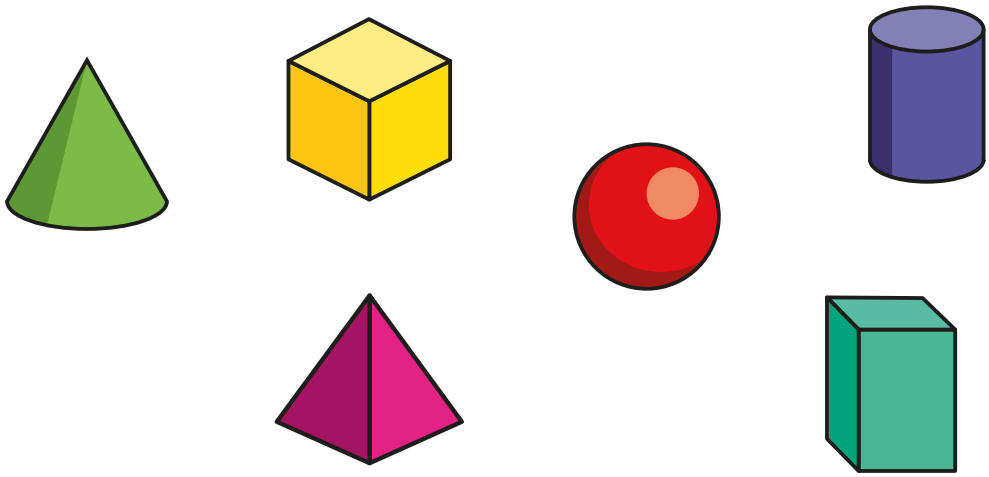

Tick the shapes that stack.

4

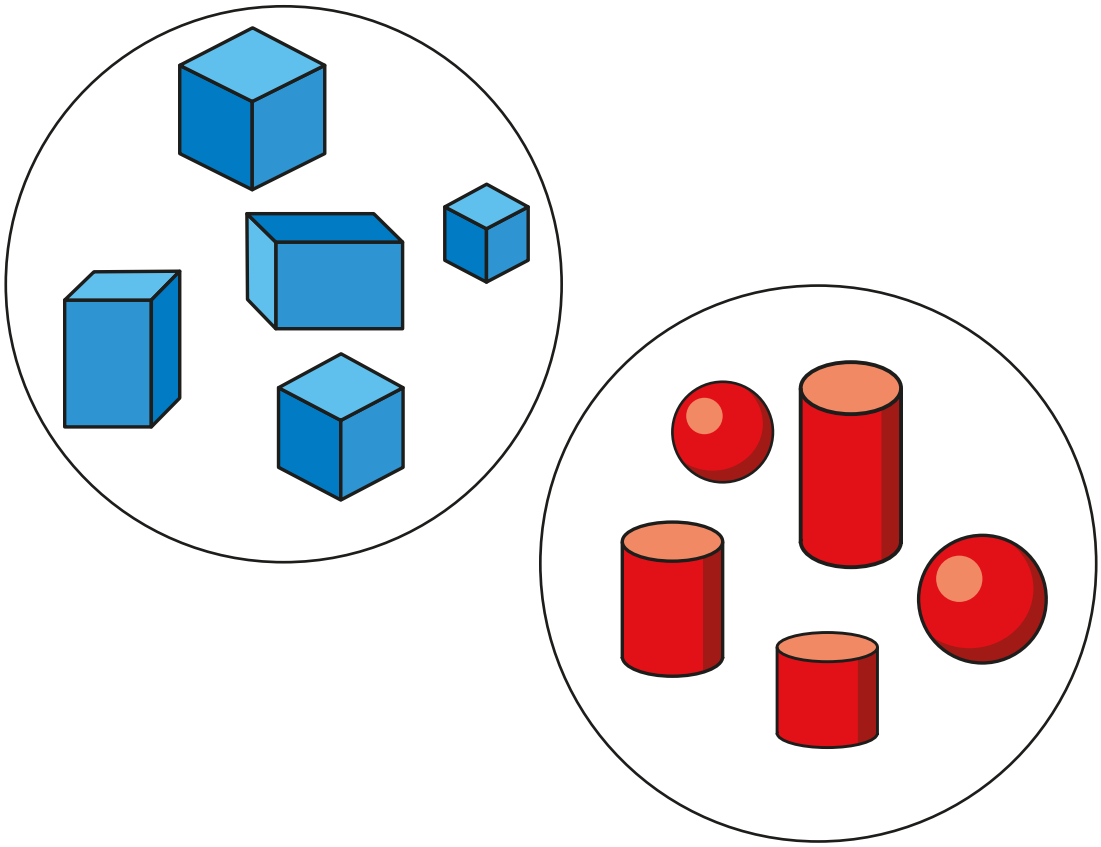

How have the shapes been sorted?

Can you sort the shapes another way?

© White Rose Maths 2019