Subtract two 4-digit numbers – one exchange

1

Th	H	T	O
1,000 1,000 1,000 1,000 1,000	100 100 100 100	10 10 10	1 1 1 1 1

a) Use the place value chart to complete the calculation.

5,435 – 3,215 = ☐

b) Use the place value chart to complete the calculation.

5,435 – 3,216 = ☐

c) Which calculation was easier? Talk about it with a partner.

d) What happens when you don't have enough counters in a column to take away?

_____

_____

2 Complete the sentences.

1 ten can be exchanged for ☐ ones.

1 hundred can be exchanged for 10 _____.

1 thousand can be exchanged for ☐ _____.

3 Complete the calculations.

a)

		H	T	O	
		3	2	7	
	–	1	1	9	

b)

		Th	H	T	O	
		7	6	7	3	
	–		1	3	4	

c)

		Th	H	T	O	
		9	8	4	5	
	–	6	2	1	6	

4 Complete the calculations.

a)

		H	T	O	
		3	2	7	
	–	1	3	2	

b)

		Th	H	T	O	
		7	6	7	3	
	–		2	8	1	

c)

		Th	H	T	O	
		9	8	4	5	
	–	2	3	6	0	

© White Rose Maths 2019

5 Complete the calculations.

a)

		Th	H	T	O	
		3	2	7	0	
	–	1	3	2	0	

c)

		Th	H	T	O	
		9	8	4	5	
	–	1	9	2	1	

b)

		Th	H	T	O	
		7	6	7	3	
	–		7	2	1	

6 Annie is calculating 3,467 – 2,148

Here are her workings.

		Th	H	T	O	
		3	4	6	7	
	–	2	1	4	8	
		1	3	2	1	

Do you agree with Annie? _____

Explain your answer.

_____

_____

7 A car costs £8,716

A motorbike costs £2,341 less than the car.

How much does the motorbike cost?

8

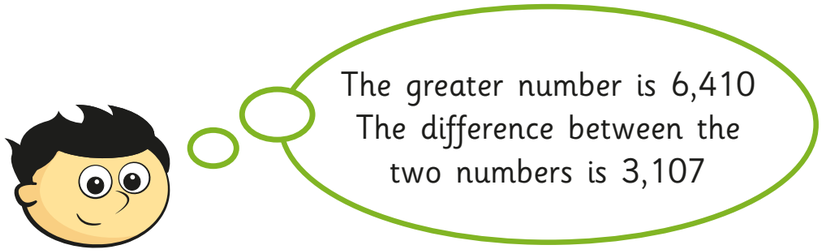

Jack is thinking of two 4-digit numbers.

What is the sum of the two numbers?

© White Rose Maths 2019