Sort 3-D shapes

1 Which shape is the odd one out?

a)

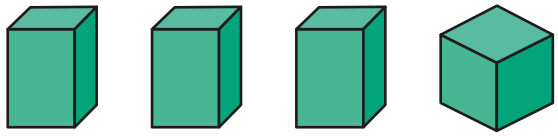

The odd one out is a _____.

b)

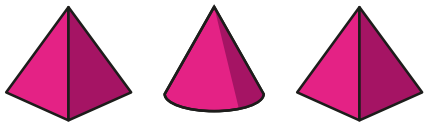

The odd one out is a _____.

2

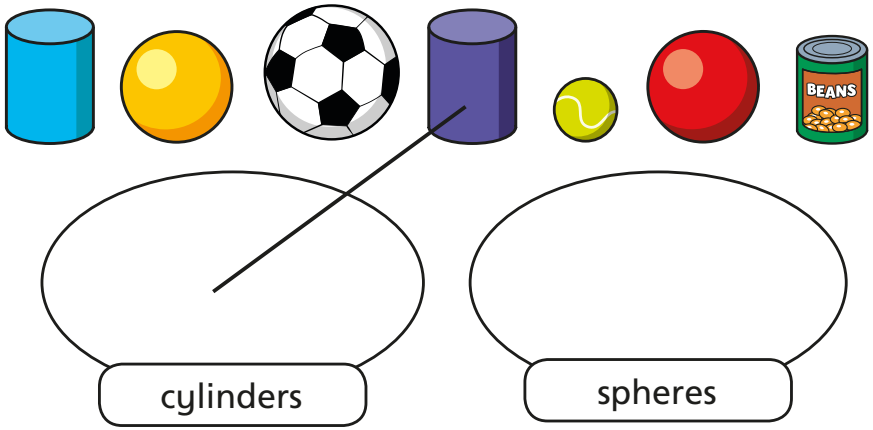

Sort the shapes into groups.

The first one has been done for you.

3

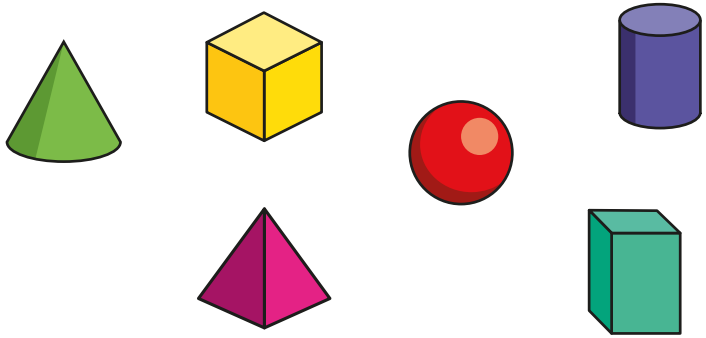

Which shapes stack?

4

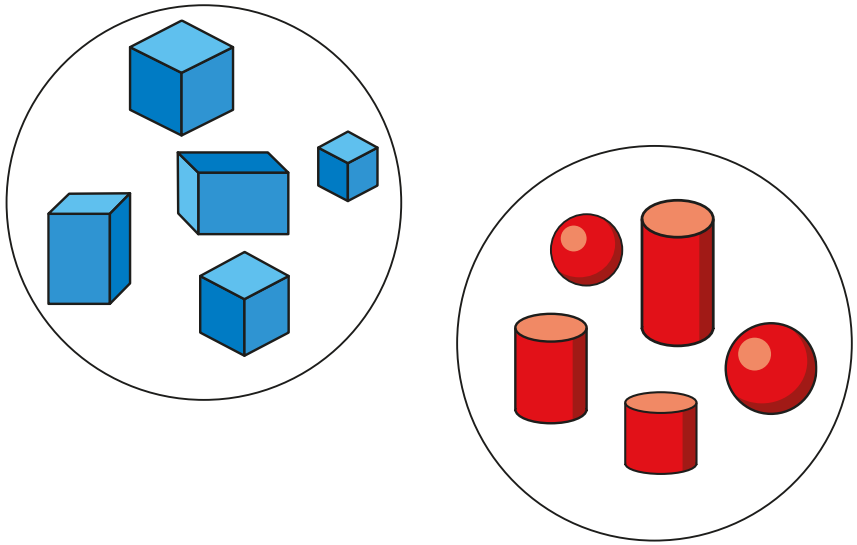

How have the shapes been sorted?

Can you sort the shapes another way?

© White Rose Maths 2019