Name: _____ Primary 5-a-day Bronze

10th January

$13 + 88$

23×4

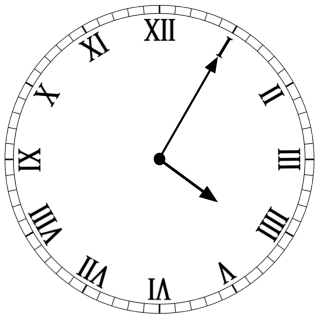

What time is shown on the clock?

minutes past

43	14	40	56	33
19	46	28	20	17

What is the biggest number you can get by **adding** any two numbers from the grid?

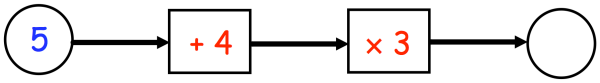

Find the missing number

© Corbettmaths 2017