Divide by 10

1

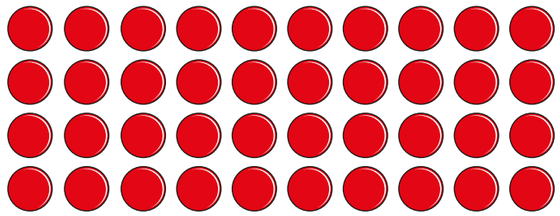

Complete the calculation shown by the array.

40 ÷ 10 = 4

2 Complete the calculations.

a) 30 ÷ 10 = 3

b) 60 ÷ 10 = 6

c) 90 ÷ 10 = 9

d) 80 ÷ 10 = 8

e) 100 ÷ 10 = 10

f) 12 = 120 ÷ 10

3

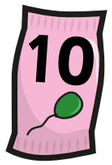

Balloons come in bags of 10

Huan has 130 balloons.

How many bags does he have?

Huan has 13 bags of 10 balloons.

4

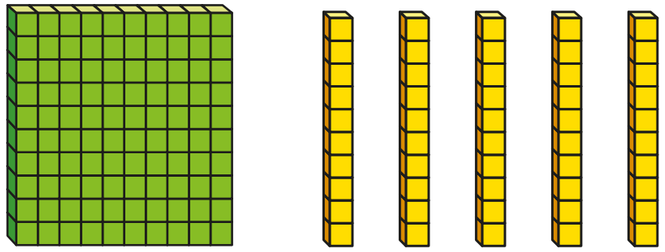

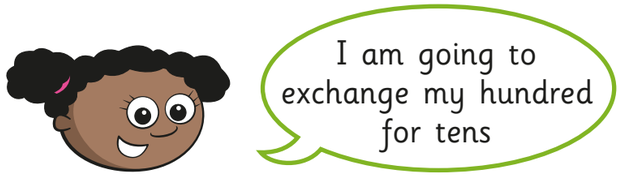

a) Whitney makes 150 using base 10

Complete the sentences.

150 = 1 hundred + 5 tens

1 hundred = 10 tens

Whitney has 15 tens altogether.

150 ÷ 10 = 15

b) Make 230 using base 10

Complete the sentences.

230 = 2 hundreds + 3 tens

2 hundreds = 20 tens

There are 23 tens altogether.

230 ÷ 10 = 23

© White Rose Maths 2019

5 Mr Smith has this amount of money.

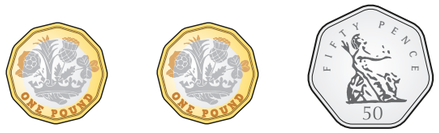

He buys some rulers costing 10p each.

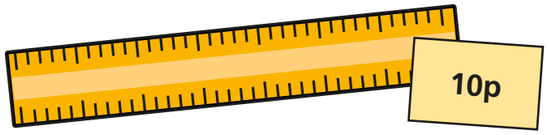

Mr Smith spends all of his money.

How many rulers does he buy?

25

6 Aisha has a bag of 10p coins.

She has £3 and 40p altogether.

How many 10p coins does Aisha have?

Aisha has 34 10p coins.

7 Fill in the missing numbers.

a) 360 ÷ 10 = 36

b) 630 ÷ 10 = 63

c) 10 × 52 = 520

d) 410 ÷ 10 = 41

e) 75 = 75 tens ÷ 10

f) 86 = 86 tens ÷ 10

8 A pool is 10 m long.

Annie and Mo are swimming lengths of the pool.

Annie swims 85 lengths.

Annie and Mo swim 1,240 m in total.

How many lengths does Mo swim?

39

9 Complete the calculations.

a) 360 ÷ 10 ÷ 3 = 12

b) 450 ÷ 10 ÷ 5 = 9

c) 720 ÷ 10 ÷ 9 = 8

d) 40 ÷ 10 ÷ 4 = 1

© White Rose Maths 2019