Compare numbers

1 Which number is smaller? Tick your answer.

100s	10s	1s
3	5	9

100s	10s	1s
7	1	2

2 Which number is greater? Tick your answer.

100s	10s	1s
8	0	5

100s	10s	1s
8	1	7

3 Tick the greater number.

100s	10s	1s
0	3	7

100s	10s	1s
3	7	0

4 Circle all the numbers greater than 350

700 **396** **299** **167** **342** **400**

5 Circle all the numbers less than 718

634 **800** **715** **720** **66** **1,000**

6 Write >, < or = to make the statements correct.

a)

100s	10s	1s
2	9	5

100s	10s	1s
3	7	2

b)

100s	10s	1s
4	0	1

100s	10s	1s
4	2	6

c)

100s	10s	1s
2	5	7

100s	10s	1s
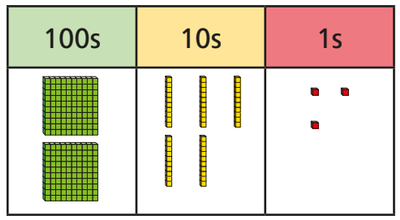		

d) Which place value columns did you have to compare in part c)?

_____

© White Rose Maths 2019

7 Write the missing phrase.

is less than | is greater than

a) 328 _____ 344

b) 916 _____ 490

c) 510 _____ 517

8

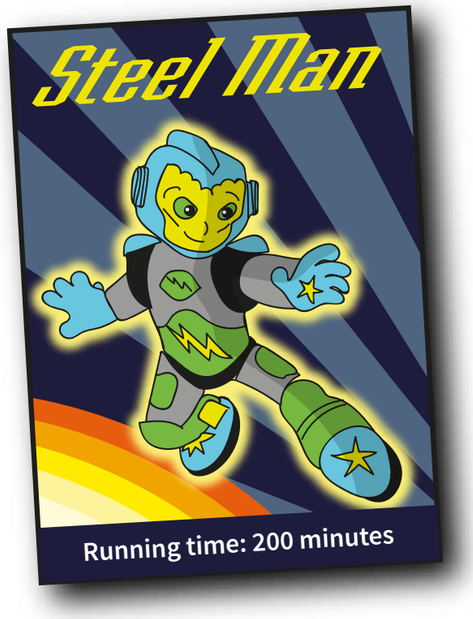

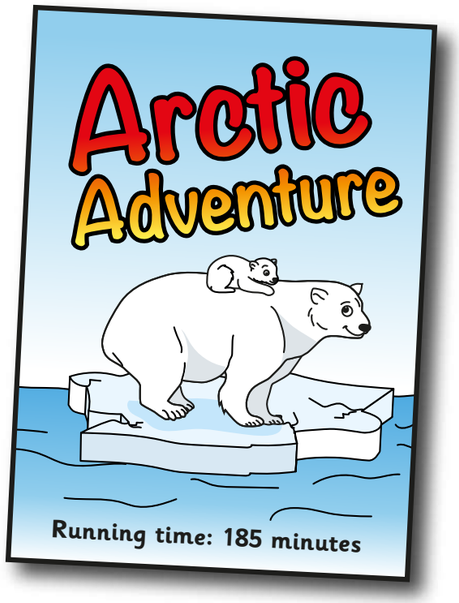

There are two films on at the cinema.

Which film lasts the longest?

_____ lasts the longest.

9 Write <, > or = to make the statements correct.

a) 176 ◯ 281

b) 397 ◯ 452

c) 757 ◯ 747

d) 812 ◯ 810

e) 1,000 ◯ 699

f) 820 ◯ 90

g) 392 ◯ 300 + 90 + 2

h) 392 ◯ 300 + 90 + 3

10 What could the missing digits be?

a) 621 is greater than _24

621 is greater than 6_4

621 is greater than 62_

b) 500 < _54

500 < 5_2

500 < 53_

11 Write all the possible missing digits.

a) 778 is less than 7_4

_____

b) 778 is less than 7_9

_____

c) 778 is less than 77_

_____

© White Rose Maths 2019