Name: _____ Primary 5-a-day Silver

11th June

$\frac{2}{3}$ of 15

40×20

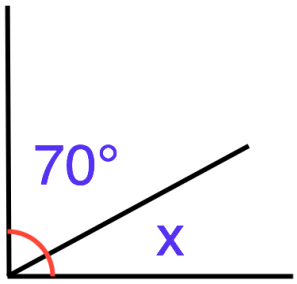

Find the size of angle x

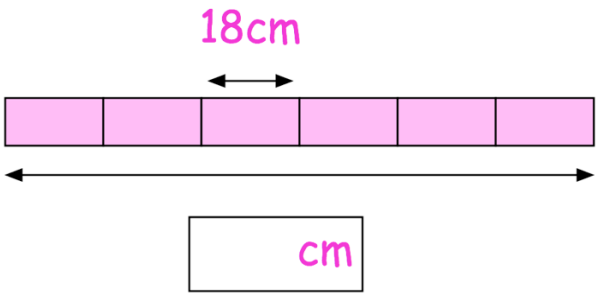

Six identical boxes are placed in a line.

The length of each box is 18cm.

What is the total length of all six boxes?

In the circles, write a multiple that belongs to each set.

numbers from 1 to 49	multiple of 10	30
numbers from 50 to 99	multiple of 20	
numbers from 100 to 149	multiple of 30	

© Corbettmaths 2017