Divide 4-digits by 1-digit

1

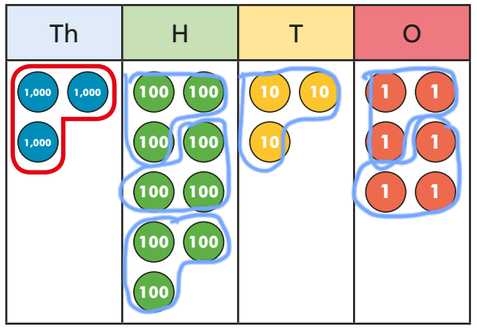

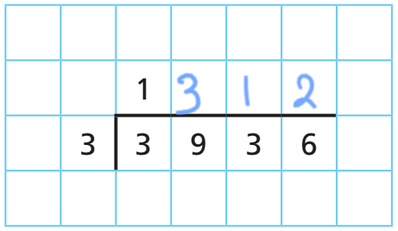

a) Circle the groups of 3 to help you complete the sentences and calculation.

The first step has been done for you.

There is 1 group of 3 thousands.

There are 3 groups of 3 hundreds.

There is 1 group of 3 tens.

There are 2 groups of 3 ones.

3,936 ÷ 3 = 1,312

b)

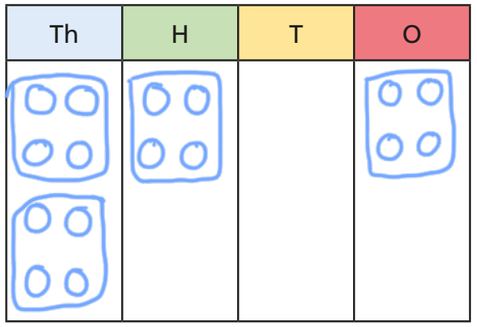

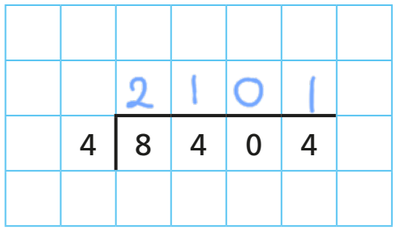

Use the place value chart to work out 8,404 ÷ 4

8,404 ÷ 4 = 2,101

2 Use the place value charts to work out the divisions.

a)

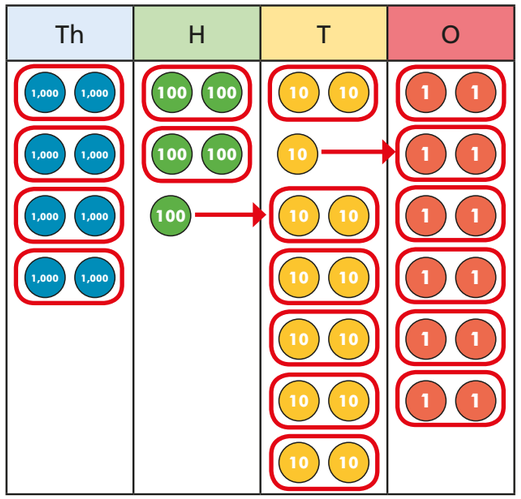

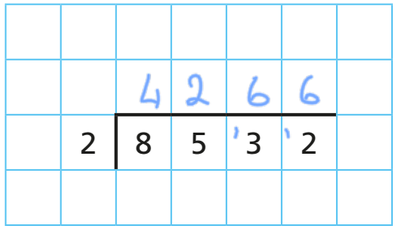

8,532 ÷ 2 = 4,266

b)

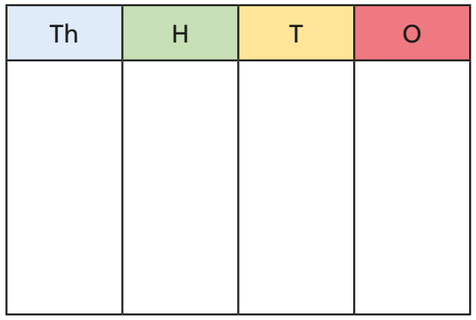

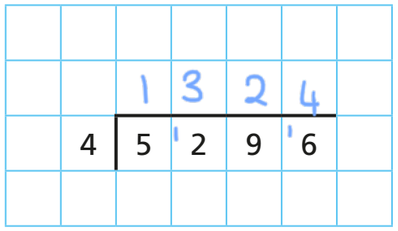

5,296 ÷ 4 = 1,324

c)

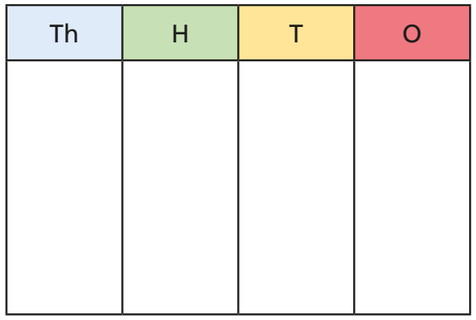

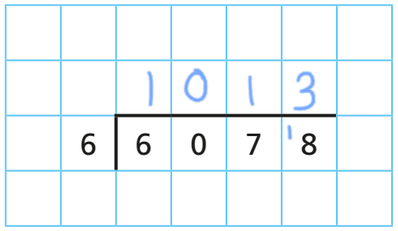

6,078 ÷ 6 = 1,013

© White Rose Maths 2019

3 Complete the divisions.

a)

	0	7	1	2	
5	3	3 5	6	1 0	

b)

	0	3	0	4	
9	2	2 7	3	3 6	

c)

	1	6	3	1	
4	6	2 5	1 2	4	

d)

	1	6	3	1	
6	9	3 7	1 8	6	

e)

	1	5	6	1	
3	4	1 6	1 8	3	

f)

	2	0	7	9	
1	2	0	7	9	

Could you have calculated the answer to part f) more efficiently?

4 Work out the values of a, b and c.

9,415						
a	a	a	a	a	a	a

a = 1,345

b	b	b	b	b	b	b	b
5,328							

b = 666

120		120		120		120	
c	c	c	c	c	c	c	c

c = 80

5 Find the missing digits.

a)

	2	2	4	1	
4	8	9	6	4	

b)

	3	2	6	2	
2	6	5	2	4	

6 Books are available to buy in three different deals.

Deal A

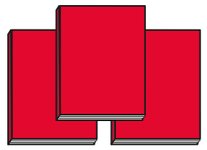

£12.99

Deal B

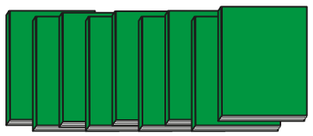

£38.16

Deal C

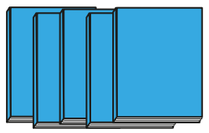

£25.60

Which is the best deal? Deal B

Show your workings.

© White Rose Maths 2019